دورة سنة 2002 العادية	امتحانات شهادة الثانوية العامة فرع علوم الحياة	وزارة التربية والتعليم العالي المديرية العامة للتربية دائرة الامتحانات
الاسم : الرقم :	مسابقة في الفيزياء المدة : ساعتان	

This exam is formed of three obligatory exercises in three pages numbered from 1 to 3. The use of non-programmable calculators is allowed.

<u>First Exercise</u> (7 points) Conservation and non-conservation of the mechanical energy

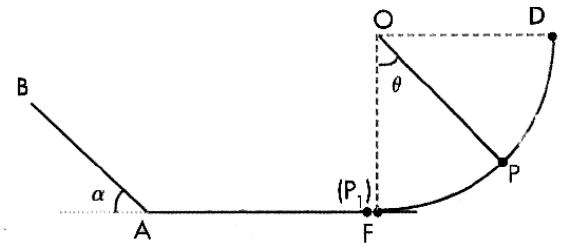

Consider a material system (S) formed of an inextensible and mass less string of length $l = 0.45$ m, having one of its ends O fixed while the other end carries a particle (P) of mass $m = 0.1$ kg.
Take $g = 10$ m/s^2.

1) (S) is shifted from its equilibrium position by $\theta_m = 90°$, while the string is under tension, and then released without initial velocity.
Take the horizontal plane containing FA as a gravitational potential energy reference for the system [(S), Earth]. We neglect friction on the axis through O and air resistance.

a) Calculate the initial mechanical energy of the system [(S), Earth] when (P) was at D.
b) Determine the expression of the mechanical energy of the system [(S), Earth] in terms of l, m, g, V and θ, where V is the speed of (P) when the string passes through a position making an angle θ with the vertical.
c) Determine the value of θ, ($0° < \theta < 90°$), for which the kinetic energy of (P) is equal to the gravitational potential energy of the system [(S), Earth].
d) Calculate the magnitude V_o of the velocity $\vec{V}_o$ of (P) as it passes through its equilibrium position.

2) Upon passing through the equilibrium position, the string is cut, and (P) enters in a head-on collision with a stationary particle (P_1) of mass ml= 0.2 kg. As a result, (P_1) is projected with a velocity $\vec{V}_1$ of magnitude $V_1 = 2$m/s. Determine the magnitude V of the velocity $\vec{V}$ of (P) right after impact knowing that $\vec{V}_o$, $\vec{V}_1$, and $\vec{V}$ are collinear.
Is the collision elastic? Justify your answer.

3) (P_1), being projected with a speed $V_1 = 2$m/s, moves along the frictionless horizontal track FA, and rises at A with the speed V_1, along the line of greatest slope of the inclined plane AB that makes an angle $\alpha = 30°$ with the horizontal.

a) Suppose now that the friction along AB is negligible. Determine the position of the point M at which (P_1) turns back.

b) In fact, AB is not frictionless; (P_1) reaches a point N and turns back, where AN = 20 cm. Calculate the variation in the mechanical energy of the system [(P_1), Earth] between A and N, and then deduce the magnitude of the force of friction (assumed constant) along AN.

Second Exercise (6 ½ points) Determination of the capacitance of a capacitor

In order to determine the capacitance C of a capacitor, we use the following components:

- a function generator (LFG) delivering an alternating sinusoidal voltage: v = Vm cos ωt (v in V and tin s), a resistor of resistance R = 50 Ω, a coil of inductance L = 0.16 H and of negligible resistance, an oscilloscope and connecting wires. Take 0.32 π = 1.

A) In a first experiment, we connect the capacitor in series with the resistor across the LFG. The oscilloscope is used to display the voltage v across the LFG on the channel Yl and the voltage vR across the resistor on the channel Y2. The adjustments of the oscilloscope are:

vertical sensitivity: 2 V/division on both channels,

horizontal sensitivity: 5 ms/division.

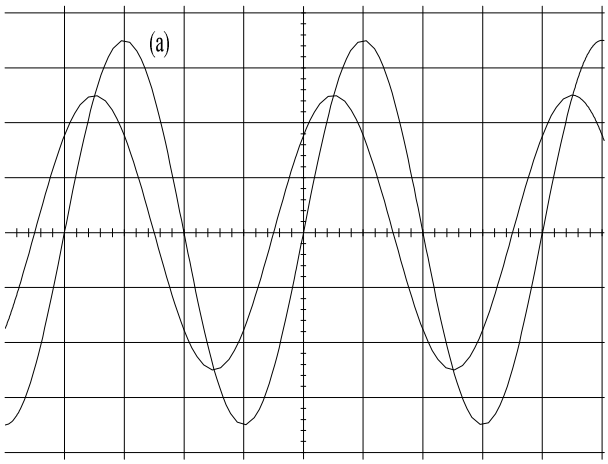

1) Draw again a diagram of the circuit showing on it the connections of the oscilloscope.
2) The waveforms displayed are represented as in the adjacent figure:
   a) Waveform (a) represents v. Why?
   b) Determine the frequency of the voltage v and the phase difference between v and vR.
   c) Using the numerical values of Vm and w, write the expressions of v and of vR as a function of time and deduce the expression of the instantaneous current i in the circuit.
   d) Knowing that the voltage vC across the capacitor is $v_C = \frac{q}{C}$ show that uC is given by

$$v_C = \frac{3.2\text{x}10^{-4}}{C} \cos(\omega t - \frac{\pi}{4})$$

   e) Determine the value of C using the law of addition of voltages by taking a particular value of the time t.

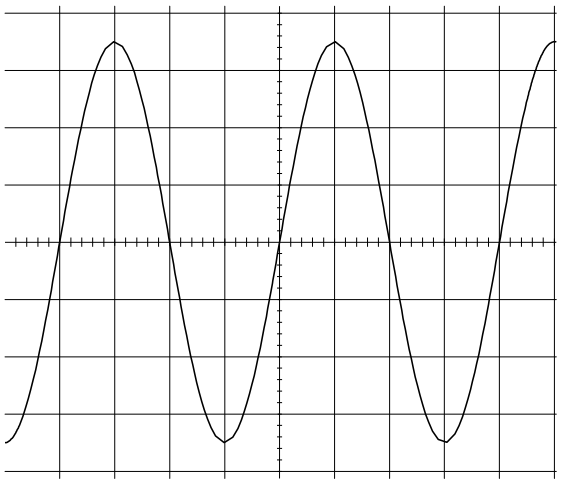

B) In a second experiment, we insert the coil in series with the previous circuit.
We thus obtain an RLC series circuit and we keep the same connections of the oscilloscope.
We observe only one waveform on the screen (the two waveforms are confounded).
The above result shows evidence of an electric phenomenon that took place.
Name this phenomenon and calculate again the value of the capacitance C.

<u>Third exercise</u> (6.5 points) Radioactivity

Given the masses of the nuclei: m($^{131}_{53}I$) = 130.87697 u; m($^{A}_{Z}Xe$) = 130.87538 u; mass of an electron = 5,5 x 10^{-4} u;

1 u = 931.5 MeV/c^2; 1 MeV = 1.6 x 10^{-13} J; h = 6,63 x 10^{-34} J.s et c = 3x10^8m/s

In order to detect a trouble in the functioning of the thyroid, we inject it with a sample of an iodine radionuclide $^{131}_{53}I$. This radionuclide has a period (half-life) of 8 days and it is a β^- emitter. The disintegration of the nuclide $^{131}_{53}I$ gives rise to a daughter nucleus $^{A}_{Z}Xe$ supposed at rest.

1) a) The disintegration of a nucleus of $^{131}_{53}I$ is accompanied by the emission of a γ radiation. Due to what is this emission?

b) Write the equation of the disintegration of $^{131}_{53}I$ nucleus.

c) Calculate the decay constant of the radionuclide. Deduce the number of the nuclei of the sample at the instant of injection, knowing that the activity of the sample, at that instant, is 1.5 x 10^5 Bq.

d) Calculate the number of the disintegrated nuclei at the end of 24 days.

2) a) Calculate the energy liberated by the disintegration of one nucleus of $^{131}_{53}I$.

b) Calculate the energy of a γ photon knowing that the associated wavelength is 3.55 x 10^{-12}m.

c) The energy of an antineutrino being 0.07 MeV, calculate the average kinetic energy of an emitted electron.

d) During the disintegration of the $^{131}_{53}I$ nuclei, the thyroid, of mass 40 g, absorbs only the average kinetic energy of the emitted electrons and that of γ photons. Knowing that the dose absorbed by a body is the energy absorbed by a unit mass of this body, calculate, in J/Kg, the absorbed dose by that thyroid during 24 days.

Solution

First Exercise (7 points)

1)

a) At D: KE = 0 J car v = 0 m/s

$P.E_g = mgl = 0.1x10x0.45=0.45$ J

$M.E = KE + P.E_g = 0.45$ J (0.75 pt)

b)

$M.E = KE + P.E_g = \frac{1}{2}mv^2 + mgh$; et $h = l\text{-}l\cos\theta$

(0.75 pt)

$M.E = \frac{1}{2}mv^2 + mgl(1-\cos\theta)$

c) M.E of the system [(S), Terre] is conserved because friction is neglected.

$M.E = M.E_D = 0.45$ J.

$P.E_g = K.E = \frac{M.E}{2} = 0.45 \text{ J} \Rightarrow P.E_g = mgl(1\text{-}\cos\theta) = 0.45 \Rightarrow \theta = 60^o$ (1 pt)

d) $M.E = M.E_F = 0.45$ J ; $P.E_{gF} = 0$.

$K.E = \frac{1}{2}mV_o^2 = 0.45 \Rightarrow V_o = 3$ m/s (0.5 pt)

2) During collision, the linear momentum of the system (P, P_1) is conserved:

$m\vec{V}_o = m\vec{V} + m_1\vec{V}_1$

$\vec{V}_o$, $\vec{V}$ et $\vec{V}_1$ are collinear: $mV_o = mV + m_1V_1 \Rightarrow V = \frac{mV_o - m_1V_1}{m_1} = -1$ m/s (1 pt)

$K.E_i$ of the system before collision: $K.E_i = \frac{1}{2}mV_o^2 = 0.45$ J.

$K.E_f$ of the system before collision: $K.E_f = \frac{1}{2}mV^2 + m_1V_1^2 = 0.45$ J.

$K.E_i = K.E_f \Rightarrow$ the collision is elastic. (0.75 pt)

3)

a) At A, $P.E_{gA} = 0$ J $\Rightarrow M.E_A = K.E_A = \frac{1}{2}m_1V_A^2 = 0.4$ J.

M.E of the system [(S), Terre] is conserved because friction is neglected, $M.E_A = M.E_M$

At M, $E_{cM} = 0$ J $\Rightarrow E_{mM} = E_{pM} = m_1gAM\sin\alpha = 0.4 \Rightarrow AM = 0.4$ m. (1 pt)

b) At N, $K.E_c = 0$ J $\Rightarrow M.E_N = P.E_{gN} = m_1gAN\sin\alpha = 0.2$ J

$\Delta E_m = E_{mN} - E_{mA} = -0.20$ J

$\Delta E_m = W_{\vec{f}} = \vec{f}.\overrightarrow{AN} = -f \times AN \Rightarrow f = \frac{-\Delta E_m}{AN} = \frac{0.2}{0.2} = 1$ N (1.25 pts)

<u>Second Exercise</u> (6 ½ points)

1) (0.5 pt)

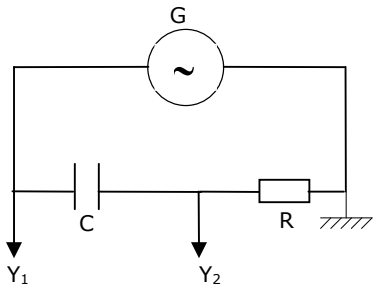

2)

a) $V_{m(a)} > V_{mb}$ (0.5 pt)

b) $T = 4(\text{div}) \times 5 = 20 \text{ ms} \Rightarrow f = \frac{1}{T} = 50 \text{ Hz}$

$T \rightarrow 4 \text{ div} \rightarrow 2\pi$

$0{,}5 \text{ div} \rightarrow \varphi \quad \Rightarrow \varphi = \frac{\pi}{4}$

v is lags behind i or v_R by $\frac{\pi}{4}$ rad. (1.25 pts)

c) $\omega = 2\pi f = 100\pi$ rad/s

$v = 7 \cos 100\pi t.$

$V_{Rm} = 2{,}5(\text{div}) \times 2 = 5 \text{ V}$

$v_R = 5 \cos(100\pi t + \frac{\pi}{4})$ and $i = \frac{v_R}{R} = 0{,}1 \cos(100\pi t + \frac{\pi}{4})$ (1.75 pts)

d) $i = \frac{dq}{dt} \Rightarrow q = \int i \, dt \Rightarrow u_C = \frac{q}{C} = \frac{1}{C}\int i \, dt = \frac{1}{C}\int [0{,}1 \cos(100\pi t + \frac{\pi}{4})] \, dt = \frac{3{,}2\text{x}10^{-4}}{C}\cos(\omega t - \frac{\pi}{4})$ (0.5 pt)

e) $v_G = v_R + v_C = Ri + v_C$

$7 \cos 100\pi t = 5 \cos(100\pi t + \frac{\pi}{4}) + \frac{3{,}2\text{x}10^{-4}}{C}\cos(\omega t - \frac{\pi}{4})$

for t = 0: $7 = 5\frac{\sqrt{2}}{2} + \frac{3{,}2\text{x}10^{-4}}{C} \text{x} \frac{\sqrt{2}}{2} \Rightarrow C = 64 \times 10^{-6} \text{ F} = 64 \ \mu\text{F}.$ (1 pt)

B- The phenomenon is the current resonance.

$f = f_o = \frac{1}{2\pi\sqrt{LC}} \Rightarrow C = \frac{1}{4\pi^2 f_o^2 L} = 64 \text{ x}10^{-6} \text{ F} = 64 \ \mu\text{F}$ (1 pt)

<u>Third exercise</u> (6.5 points)

1)

a) The emission of γ ray is due to the de-excitation of the daughter nucleus. (0.25 pt)

b) $^{131}_{53}I \rightarrow {}^{A}_{Z}Xe + {}^{0}_{-1}e + {}^{0}_{0}\bar{\nu} + {}^{0}_{0}\gamma$

The law of conservation of charge number gives: 53 = Z – 1 thus Z = 54.

The law of conservation of mass number gives: 131 = A thus A = 131. (0.75 pt)

c) $\lambda = \frac{\ln 2}{T} = \frac{0.693}{T_{(s)}} = 10^{-6}\ s$. (0.5 pt)

$A_o = \lambda N_o \Rightarrow N_o = \frac{A_o}{\lambda} = 1.5\times10^{11}$ nuclei (0.5 pt)

d) t = 24 days = 3 T, and the number of disintegrated at the end of 3T is: $N-N_o$

$N = \frac{N_o}{2^3} \Rightarrow N - N_o = 1.31\times10^{11}$ nuclei (1 pt)

2)

a) (1 pt)

$E = \Delta m \times c^2 = (m_{before} - m_{after})c^2 = (0.00104)\times931.5 = 0.96876\ MeV = 0.96876\times1.6\times10^{-13} = 1.55\times10^{-13}\ J$

b) $E_{ph} = \frac{hc}{\lambda} = 5.6\times10^{-14}\ J = 0.35\ MeV$ (0.75 pt)

c) The principe of conservation of energy gives:

$E = K.E(Xe) + E_{ph} + E(\bar{\nu}) + K.E(\beta^-)$

$0.96876 = 0 + 0.35 + 0.07 + K.E(\beta^-) \Rightarrow K.E(\beta^-) = 0.55\ MeV = 0{,}88\times10^{-13}\ J$ (0.5 pts)

d) The energy absorbed by the thyroid during the disintegration of a single nucleus is:

$E_1 = 0.55 + 0.35 = 0.9\ MeV$

For t = 24 days, $E_2 = E_1 \times 1.31\times10^{11} = 1.18\times10^{11}\ MeV = 1.89\times10^{-2}\ J$

$D = \frac{E_2}{mass} = \frac{1.89\times10^{-2}}{0.04} = 0.47\ J/kg$ (1.25 pts)